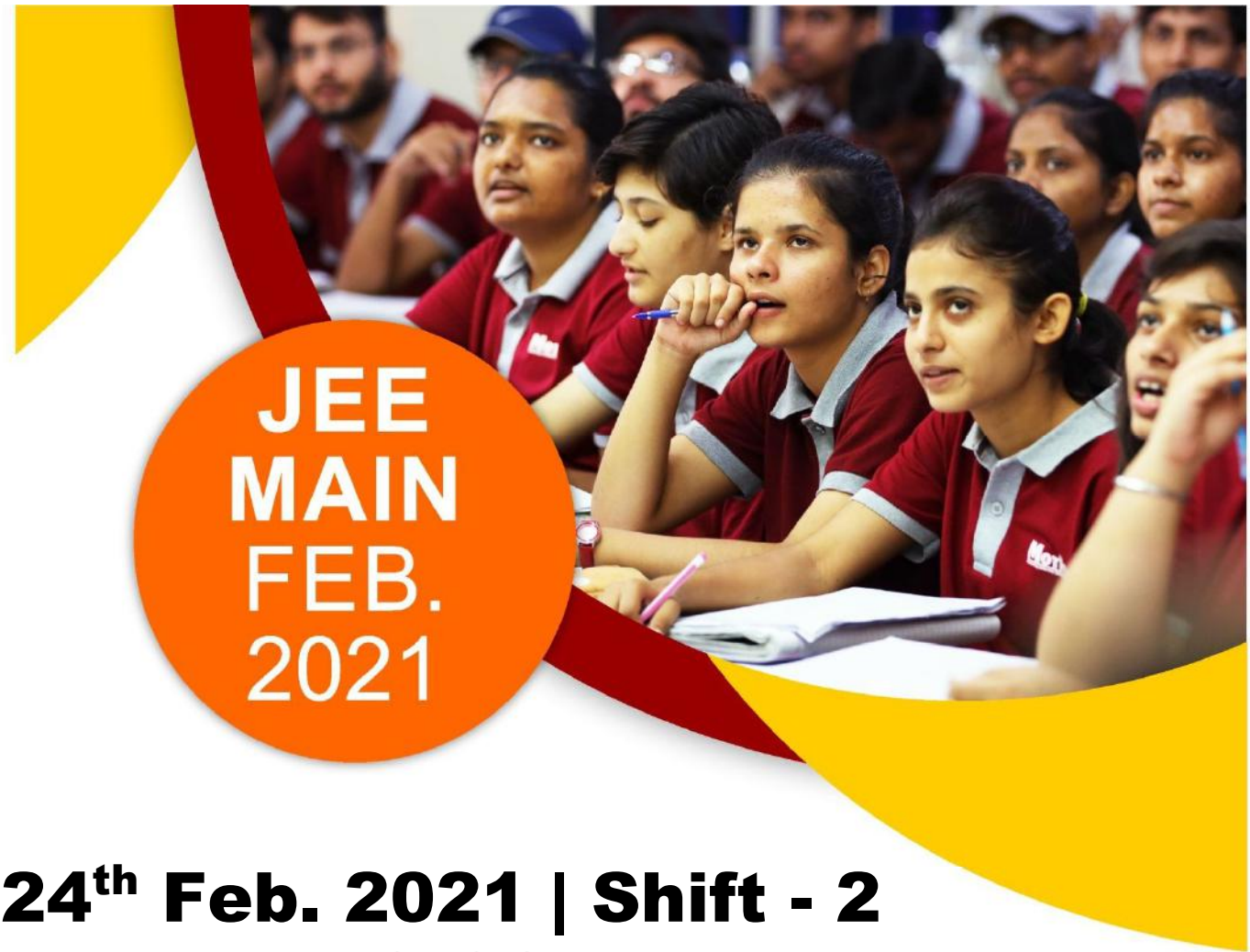

24th Feb. 2021 | Shift - 2
PHYSICS

JEE I NEET I Foundation

MOTION™

25000+
SELECTIONS SINCE 2007

1. Zener breakdown occurs in a p-n junction having p and n both :
(1) lightly doped and have wide depletion layer.
(2) heavily doped andhave narrow depletion layer.
(3) heavily doped and have wide depletion layer.
(4) lightly doped and have narrow depletion layer.

Ans. **(2)**

Sol. The zener breakdown occurs in the heavily doped p-n junction diode. Heavily doped p-n junction diodes have narrow depletion region.

2. According to Bohr atom model, in which of the following transitions will the frequency be maximum?
(1)n=2 to n=1 (2)n=4 to n =3 (3)n=5 to n=4 (4)n=3 to n=2

Ans. **(1)**

Sol.

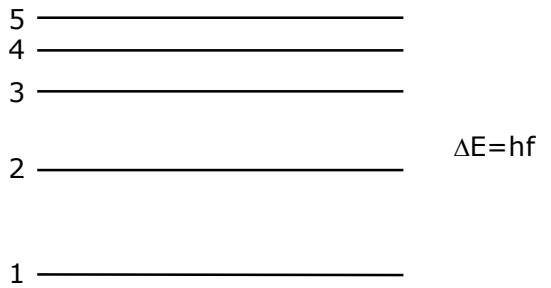

f is more for transition from n = 2 to n = 1.

3. An X-ray tube is operated at 1.24 million volt. The shortest wavelength of the produced photon will be :
(1) 10^{-2} nm (2)10^{-3} nm (3)10^{-4} nm (4)10^{-1} nm

Ans. **(2)**

Sol. $\lambda_{min} = \frac{hc}{eV}$

$\lambda_{min} = \frac{1240nm - eV}{1.24 \times 10^6}$

$\lambda_{min} = 10^{-3}nm$

4. On the basis of kinetic theory of gases, the gas exerts pressure because its molecules:
(1) suffer change in momentum when impinge on the walls of container.
(2) continuously stick to the walls of container.
(3) continuously lose their energy till it reaches wall.
(4) are attracted by the walls of container.

Ans. **(1)**

Sol. On the basis of kinetic theory of gases, the gas pressure is due to the molecules suffering change in momentum when impinge on the walls of container.

5.

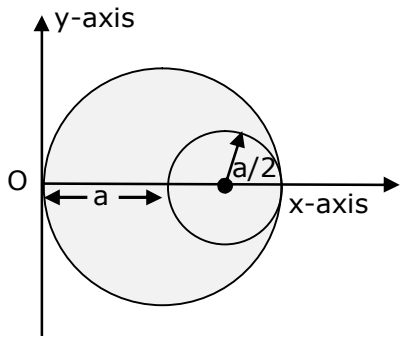

A circular hole of radius $\left(\frac{a}{2}\right)$ is cut out of a circular disc of radius 'a' shown in figure. The centroid of the remaining circular portion with respect to point 'O' will be :

(1) $\frac{10}{11}a$ (2) $\frac{2}{3}a$ (3) $\frac{1}{6}a$ (4) $\frac{5}{6}a$

Ans. **(4)**

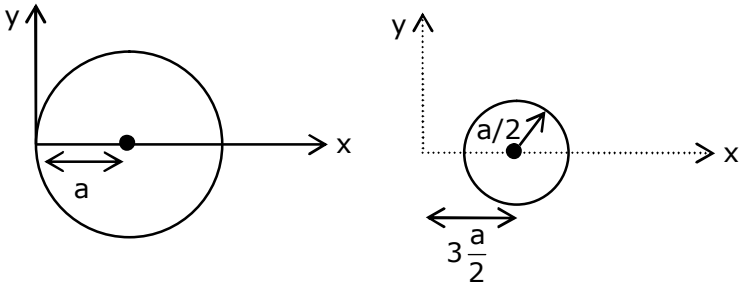

Sol. Let σ is the surface mass density of disc.

$$X_{com} = \frac{(\sigma \times \pi a^2 \times a) - (\sigma \frac{\pi a^2}{4} \times \frac{3a}{2})}{\sigma \pi a^2 - \frac{\sigma \pi a^2}{4}}$$

$$X_{com} = \frac{a - 3\frac{a}{8}}{1 - \frac{1}{4}}$$

$$X_{com} = \frac{\frac{5a}{8}}{\frac{3}{4}}$$

$$X_{com} = \frac{5a}{6}$$

6. Given below are two statements :
Statement I : PN junction diodes can be used to function as transistor, simply by connecting two diodes, back to back, which acts as the base terminal.
Statement II : In the study of transistor, the amplification factor β indicates ratio of the collector current to the base current.
In the light of the above statements, choose the correct answer from the options given below.
(1) Statement I is false but Statement II is true.
(2) Both Statement I and Statement II are true
(3) Statement I is true but Statement II is false.
(4) Both Statement I and Statement II are false

Ans. **(1)**
Sol. **S-1**
Statement 1 is false because in case of two discrete back to back connected diodes, there are four doped regions instead of three and there is nothing that resembles a thin base region between an emitter and a collector.
S-2
Statement-2 is true, as

$$\beta = \frac{I_C}{I_B}$$

7. When a particle executes SHM, the nature of graphical representation of velocity as a function of displacement is :
(1)elliptical (2)parabolic (3)straight line (4)circular

Ans. **(1)**
Sol. We know that is SHM;

$$V = \omega\sqrt{A^2 - x^2}$$

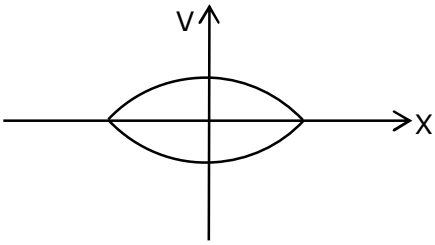

elliptical

8. Match List – I with List – II.

	List – I	List - II
(a)	Source of microwave frequency	(i) Radioactive decay of nucleus
(b)	Source of infrared frequency	(ii) Magnetron
(c)	Source of Gamma Rays	(iii) Inner shell electrons
(d)	Source of X-rays	(iv) Vibration of atoms and molecules
		(v) LASER
		(vi) RC circuit

Choose the correct answer from the options given below :
(1) (a)-(ii),(b)-(iv),(c)-(i),(d)-(iii)
(2) (a)-(vi),(b)-(iv),(c)-(i),(d)-(v)
(3) (a)-(ii),(b)-(iv),(c)-(vi),(d)-(iii)
(4) (a)-(vi),(b)-(v),(c)-(i),(d)-(iv)

Ans. **(1)**
Sol. (a) Source of microwave frequency – (ii) Magnetron
(b) Source of infra red frequency – (iv) Vibration of atom and molecules
(c) Source of gamma ray – (i) Radio active decay of nucleus
(d) Source of X-ray – (iii) inner shell electron

9. 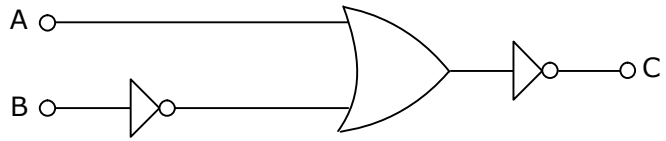

The logic circuit shown above is equivalent to :

(1) 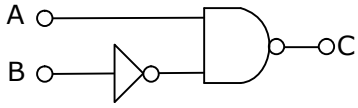

(2) 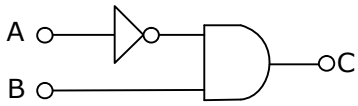

(3) 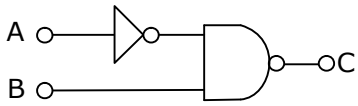

(4) 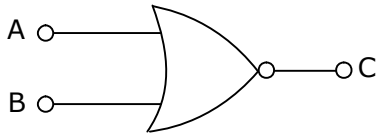

Ans. **(2)**

Sol. 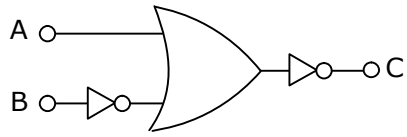

$C = \overline{A + \overline{B}}$

$C = \overline{A}.B$

10. If the source of light used in a Young's double slit experiment is changed from red to violet:
(1)the fringes will become brighter.
(2)consecutive fringe lineswill come closer.
(3)the central bright fringe will become a dark fringe.
(4)the intensity of minima will increase.

Ans. **(2)**

Sol. $\beta = \frac{\lambda D}{d}$

As $\lambda_v < \lambda_R$

$\Rightarrow \beta_v < \beta_R$

$\therefore$ Consecutive fringe line will come closer.

$\therefore$ (2)

11. A body weighs 49 N on a spring balance at the north pole. What will be its weight recorded on the same weighing machine, if it is shifted to the equator?

[Use $g = \frac{GM}{R^2}$ = 9.8 ms^{-2} and radius of earth, R = 6400 km.]

(1)49 N (2) 49.83 N (3) 49.17 N (4) 48.83 N

Ans. **(4)**

Sol. At north pole, weight

Mg = 49

Now, at equator

$g' = g - \omega^2 R$

$\Rightarrow Mg' = M(g - \omega^2 R)$

$\Rightarrow$ weight will be less than Mg at equator.

12.

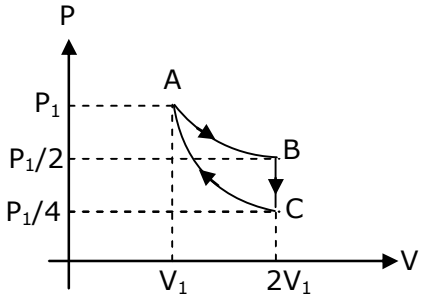

If one mole of an ideal gas at (P_1, V_1) is allowed to expand reversibly and isothermally (A to B) its pressure is reduced to one-half of the original pressure (see figure). This is followed by a constant volume cooling till its pressure is reduced to one-fourth of the initial value (B→C). Then it is restored to its initial state by a reversible adiabatic compression (C to A). The net workdone by the gas is equal to :

(1)0 (2)$-\frac{RT}{2(\gamma-1)}$ (3)$RT\left[\ln 2-\frac{1}{2(\gamma-1)}\right]$ (4)RT ln2

Ans. **(3)**

Sol. AB → Isothermal process

$W_{AB} \rightarrow nRT \ln 2 = RT \ln 2$

BC → Isochoric process

$W_{BC} = 0$

CA → Adiabatic process

$$W_{CA} = \frac{P_1V_1 - \frac{P_1}{4} X 2V_1}{1-\gamma} = \frac{P_1V_1}{2(1-\gamma)} = \frac{RT}{2(1-\gamma)}$$

$$W_{ABCA} = RT\ell n2 + \frac{RT}{2(1-\gamma)}$$

$$= RT\left[\ell n2 - \frac{1}{2(\gamma-1)}\right]$$

13. The period of oscillation of a simple pendulum is $T = 2\pi\sqrt{\frac{L}{g}}$. Measured value of 'L' is 1.0 m from meter scale having a minimum division of 1 mm and time of one complete oscillation is 1.95 s measured from stopwatch of 0.01 s resolution. The percentage error in the determination of 'g' will be :

(1)1.33 % (2)1.30 % (3)1.13 % (4)1.03 %

Ans. **(3)**

Sol. $T = 2\pi\sqrt{\frac{\ell}{g}}$

$$T^2 = 4\pi^2\left[\frac{\ell}{g}\right]$$

$$g = 4\pi^2\left[\frac{\ell}{T^2}\right]$$

$$\frac{\Delta g}{g} = \frac{\Delta\ell}{\ell} + \frac{2\Delta T}{T}$$

$$= \left[\frac{1mm}{1m} + \frac{2(10\times10^{-3})}{1.95}\right]\times 100$$

= 1.13 %

14.

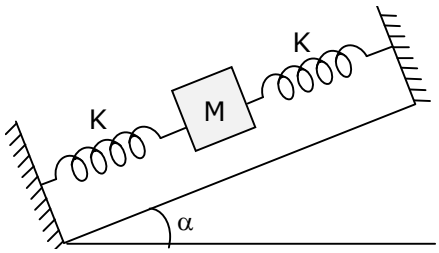

In the given figure, a body of mass M is held between two massless springs, on a smooth inclined plane. The free ends of the springs are attached to firm supports. If each spring has spring constant k, the frequency of oscillation of given body is :

(1) $\frac{1}{2\pi}\sqrt{\frac{2k}{Mg\sin\alpha}}$ (2) $\frac{1}{2\pi}\sqrt{\frac{k}{Mg\sin\alpha}}$

(3) $\frac{1}{2\pi}\sqrt{\frac{2k}{M}}$ (4) $\frac{1}{2\pi}\sqrt{\frac{k}{2M}}$

Ans. **(1)**

Sol. Equivalent K = K + K = 2K

Now, $T = 2\pi\sqrt{\frac{m}{K_{eq}}}$

$\Rightarrow T = 2\pi\sqrt{\frac{m}{2k}}$

$\therefore f = \frac{1}{2\pi}\sqrt{\frac{2k}{m}}$

15.

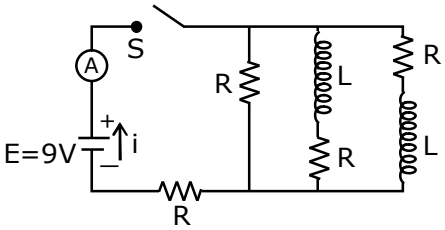

Figure shows a circuit that contains four identical resistors with resistance R = 2.0 Ω. Two identical inductors with inductance L = 2.0 mH and an ideal battery with emf E = 9.V. The current 'i' just after the switch 's' is closed will be :

(1) 9A (2) 3.0 A (3) 2.25 A (4) 3.37 A

Ans. **(3)**

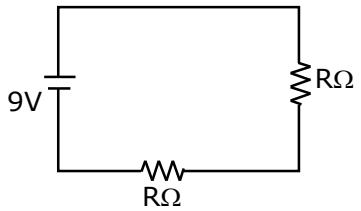

Sol. When switch S is closed-

Given : v = 9v
From V = IR

$I = \frac{v}{R}$

$R_{eq.} = 2+2 = 4\Omega$

$I = \frac{9}{4} = 2.25$ A

16. The de Broglie wavelength of a proton andα-particle are equal. The ratio of their velocities is :
(1) 4:2 (2) 4:1 (3) 1:4 (4) 4:3

Ans. **(2)**

Sol. From De-broglie's wavelength :-

$\lambda = \frac{h}{mv}$

Given $\lambda_P = \lambda_\alpha$

$v \alpha \frac{1}{m}$

$\frac{v_p}{v_\alpha} = \frac{m_\alpha}{m_p} = \frac{4m_p}{m_p} = \frac{4}{1}$

17. Two electrons each are fixed at a distance '2d'. A third charge proton placed at the midpoint is displaced slightly by a distance x (x<<d) perpendicular to the line joining the two fixed charges. Proton will execute simple harmonic motion having angular frequency:
(m = mass of charged particle)

(1) $\left(\frac{q^2}{2\pi\varepsilon_0 md^3}\right)^{\frac{1}{2}}$ (2) $\left(\frac{\pi\varepsilon_0 md^3}{2q^2}\right)^{\frac{1}{2}}$ (3) $\left(\frac{2\pi\varepsilon_0 md^3}{q^2}\right)^{\frac{1}{2}}$ (4) $\left(\frac{2q^2}{\pi\varepsilon_0 md^3}\right)^{\frac{1}{2}}$

Ans. **(1)**

Sol.

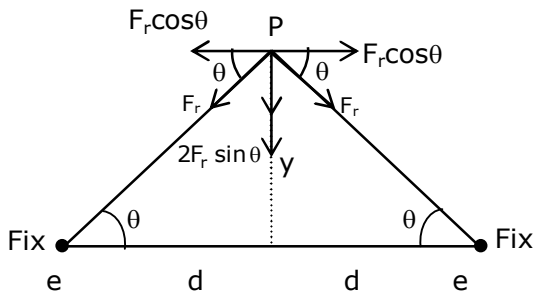

Restoring force on proton :-

$$F_r = \frac{2Kq^2y}{\left[d^2 + y^2\right]^{\frac{3}{2}}}$$

Y <<< d

$$F_r = \frac{2kq^2y}{d^3} = \frac{q^2y}{2\pi\varepsilon_o d^3} = ky$$

$$K = \frac{q^2}{2\pi\varepsilon_0 d^3}$$

Angular Frequency :-

$$\omega = \sqrt{\frac{k}{m}}$$

$$\omega = \sqrt{\frac{q^2}{2\pi\varepsilon_0 md^3}}$$

18. A soft ferromagnetic material is placed in an external magnetic field. The magnetic domains :
(1) decrease in size and changes orientation.
(2) may increase or decrease in size and change its orientation.
(3) increase in size but no change in orientation.
(4) have no relation with external magnetic field.

Ans. **(2)**

Sol. Atoms of ferromagnetic material in unmagnetised state form domains inside the ferromagnetic material. These domains have large magnetic moment of atoms. In the absence of magnetic field, these domains have magnetic moment in different directions. But when the magnetic field is applied, domains aligned in the direction of the field grow in size and those aligned in the direction opposite to the field reduce in size and also its orientation changes.

19. Which of the following equations represents a travelling wave?
(1) $y = Ae^{-x^2}(vt + \theta)$
(2) $y = A\sin(15x - 2t)$
(3) $y = Ae^{x}\cos(\omega t - \theta)$
(4) $y = A\sin x\cos\omega t$

Ans. **(2)**

Sol. Y = F(x,t)
For travelling wave y should be linear function of x and t and they must exist as (x±vt)
Y = A sin (15x-2t) → linear function in x and t.

20. A particle is projected with velocity v_0 along x-axis. A damping forceis acting on the particle which is proportional to the square of the distance from the origin i.e. ma = $-\alpha x^2$. The distance at which the particle stops :
(1) $\left(\frac{2v_0}{3\alpha}\right)^{\frac{1}{3}}$ (2) $\left(\frac{3v_0^2}{2\alpha}\right)^{\frac{1}{2}}$ (3) $\left(\frac{3v_0^2}{2\alpha}\right)^{\frac{1}{3}}$ (4) $\left(\frac{2v_0^2}{3\alpha}\right)^{\frac{1}{2}}$

Ans. **Bonus**

Sol. $a = \frac{vdv}{dx}$

$$\int_{v_i}^{v_f} Vdv = \int_{x_i}^{x_f} adx$$

Given :- $v_i = v_0$

$V_f = 0$

$X_i = 0$

$X_f = x$

From Damping Force : $a = -\frac{\alpha x^2}{m}$

$$\int_{V_0}^{O} VdV = -\int_{o}^{x} \frac{\alpha x^2}{m} dx$$

$$-\frac{v_0^2}{2} = \frac{-\alpha}{m}\left[\frac{x^3}{3}\right]$$

$$x = \left[\frac{3mv_0^2}{2\alpha}\right]^{\frac{1}{3}}$$

1. A uniform metallic wire is elongated by 0.04 m when subjected to a linear force F. The elongation, if its length and diameter is doubled andsubjected to the same force will be _____ cm.

Ans. **2**

Sol.

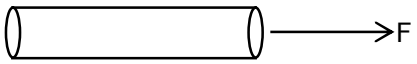

$$y = \frac{F/A}{\Delta\ell/\ell}$$

$$\Rightarrow \frac{F}{A} = y\frac{\Delta\ell}{\ell}$$

$$\Rightarrow \frac{F}{A} = y \times \frac{0.04}{\ell} \quad ...(1)$$

When length & diameter is doubled.

$$\Rightarrow \frac{F}{4A} = y \times \frac{\Delta\ell}{2\ell} \quad ...(2)$$

$(1) \div (2)$

$$\frac{F/A}{F/4A} = \frac{y \times \frac{0.04}{\ell}}{y \times \frac{\Delta\ell}{2\ell}}$$

$$4 = \frac{0.04 \times 2}{\Delta\ell}$$

$\Delta\ell = 0.02$

$\Delta\ell = 2 \times 10^{-2}$

$\therefore x = 2$

2. A cylindrical wire of radius 0.5 mm and conductivity 5×10^7 S/m is subjected to an electric field of 10 mV/m. The expected value of current in the wire will be $x^3\pi$ mA. The value of x is _____.

Ans. **5**

Sol. We know that

$J = \sigma E$

$\Rightarrow J = 5\times10^7\times10\times10^{-3}$

$\Rightarrow J = 50\times10^4\ A/m^2$

Currentflowing ;

$I = J \times \pi R^2$

$I = 50\times10^4 \times\pi(0.5\times10^{-3})^2$

$I = 5\times10^4\times\pi\times0.25\times10^{-6}$

$I = 125\times10^{-3}\pi$

X = 5

3. Two cars are approaching each other at an equal speed of 7.2 km/hr. When they see each other, both blow horns having frequency of 676 Hz. The beat frequency heard by each driver will be _____ Hz. [Velocity of sound in air is 340 m/s.]

Ans. **8**

Sol.

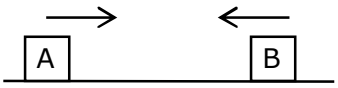

Speed = 7.2 km/h = 2 m/s

Frequency as heard by A

$$f_A' = f_B\left(\frac{v+v_0}{v-v_s}\right)$$

$$f_A' = 676\left(\frac{340+2}{340-2}\right)$$

$$f_A' = 684\text{Hz}$$

$$\therefore f_{Beat} = f_A' - f_B$$

=684-676

= 8 Hz

4. A uniform thin bar of mass 6 kg and length 2.4 meter is bent to make an equilateral hexagon. The moment of inertia about an axis passing through the centre of mass and perpendicular to the plane of hexagon is _____$\times10^{-1}$ kg m^2.

Ans. **8**

Sol.

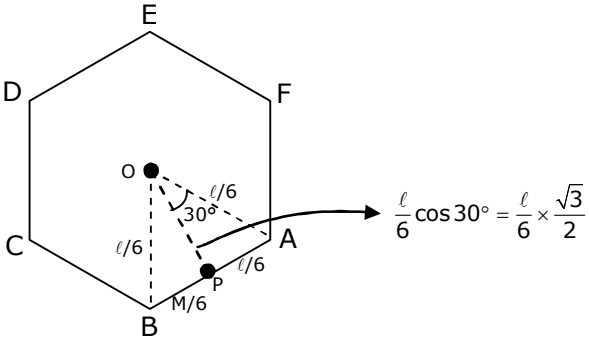

MOI of AB about P : $I_{AB_P} = \dfrac{\frac{M}{6}\left(\frac{\ell}{6}\right)^2}{12}$

MOI of AB about O,

$$I_{AB_O} = \left[\frac{\frac{M}{6}\left(\frac{\ell}{6}\right)^2}{12} + \frac{M}{6}\left(\frac{\ell}{6}\frac{\sqrt{3}}{2}\right)^2\right]$$

$$I_{Hexagon_0} = 6I_{AB_0} = M\left[\frac{\ell^2}{12\times 36} + \frac{\ell^2}{36}\times\frac{3}{4}\right]$$

$$= \frac{6}{100}\left[\frac{24\times 24}{12\times 36} + \frac{24\times 24}{36}\times\frac{3}{4}\right]$$

$= 0.8\ kgm^2$

$= 8\times 10^{-2}\ kg/m^2$

5.

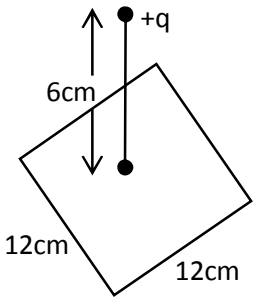

A point charge of +12 μC is at a distance 6 cm vertically above the centre of a square of side 12 cm as shown in figure. The magnitude of the electric flux through the square will be _____ $\times 10^3\ Nm^2/C$.

Ans. **226**

Sol. Using Gauss law, it is a part of cube of side 12 cm and charge at centre so;

$$\phi = \frac{Q}{6\varepsilon_0} = \frac{12\mu c}{6\varepsilon_0} = 2\times 4\pi\times 9\times 10^9\times 10^{-6}$$

$= 226\times 10^3\ Nm^2/C$

6. Two solids A and B of mass 1 kg and 2 kg respectively are moving withequal linear momentum. The ratio of their kinetic energies $(K.E.)_A : (K.E.)_B$ will be $\frac{A}{1}$. So the value of A will be _____.

Ans. **2**

Sol. Given that, $\frac{M_1}{M_2} = \frac{1}{2}$

Also, $p_1 = p_2 = p$

$\Rightarrow M_1V_1 = M_2V_2 = p$

Also, we know that

$$K = \frac{p^2}{2M} \Rightarrow K_1 = \frac{p^2}{2M_1} \& \Rightarrow K_2 = \frac{p^2}{2M_2}$$

$$\Rightarrow \frac{K_1}{K_2} = \frac{p^2}{2M_1} \times \frac{2M_2}{p^2} \Rightarrow \frac{K_1}{K_2} = \frac{M_2}{M_1} = \frac{2}{1}$$

$$\Rightarrow \frac{A}{1} = \frac{2}{1} \Rightarrow \therefore A = 2$$

7. The root mean square speed of molecules of a given mass of a gas at 27°C and 1 atmosphere pressure is 200 ms^{-1}. The root mean square speed of molecules of the gas at 127°C and 2 atmosphere pressure is $\frac{x}{\sqrt{3}}$ ms^{-1}. The value of x will be _____.

Ans. **400 m/s**

Sol. $V_{rms}\sqrt{\frac{3RT_1}{M_0}}$

$$200 = \sqrt{\frac{3R \times 300}{M_0}} \quad ...(1)$$

Also, $$\frac{x}{\sqrt{3}} = \sqrt{\frac{3R \times 400}{M_0}} \quad ...(2)$$

$(1) \div (2)$

$$\frac{200}{x/\sqrt{3}} = \sqrt{\frac{300}{400}} = \sqrt{\frac{3}{4}}$$

$\Rightarrow x = 400$ m/s

8. A series LCR circuit is designed to resonate at an angular frequency $\omega_0 = 10^5 rad/s$. The circuit draws 16W power from 120 V source at resonance. The value of resistance 'R' in the circuit is _____ Ω.

Ans. **900**

Sol. $P = \frac{V^2}{R}$

$$16 = \frac{120^2}{R} \Rightarrow R = \frac{14400}{16}$$

$\Rightarrow R = 900\Omega$

9. An electromagnetic wave of frequency 3 GHz enters a dielectric medium of relative electric permittivity 2.25 from vacuum. The wavelength of this wave in that medium wil be _____ $\times 10^{-2}$ cm.

Ans. 667

Sol. f = 3GHz, ε_r = 2.25

$$v = \lambda f \Rightarrow \lambda = \frac{v}{f}$$

$$C = \frac{1}{\sqrt{\mu_0 \varepsilon_0}}$$

$$v = \frac{1}{\sqrt{\mu_0 \mu_r \varepsilon_0 \varepsilon_r}} \Rightarrow \lambda = \frac{1}{f.\sqrt{\mu_0 \varepsilon_0}.\sqrt{\mu_r \varepsilon_r}.f}$$

$$\Rightarrow \lambda = \frac{C}{f.\sqrt{\mu_r}.\sqrt{\varepsilon_r}} \Rightarrow \lambda = \frac{3 \times 10^8}{3 \times 10^9 \times \sqrt{1} \times \sqrt{2.25}}$$

$$\Rightarrow \lambda = 667 \times 10^{-2}\,\text{cm}$$

10. A signal of 0.1 kW is transmitted in a cable. The attenuation of cable is -5 dB per km and cable length is 20 km. the power received at receiver is 10^{-x}W. The value of x is _____.

[Gain in dB = 10 $\log_{10}\left(\frac{P_0}{P_i}\right)$]

Ans. **8**

Sol. Power of signal transmitted : P_i = 0.1 Kw = 100w

Rate of attenuation = -5 dB/Km

Total length of path = 20 km

Total loss suffered = -5×20=-100dB

Gain in dB = 10 $\log_{10}\frac{P_0}{P_i}$

$$-100 = 10\log_{10}\frac{P_0}{P_i}$$

$$\Rightarrow \log_{10}\frac{P_i}{P_0} = 10$$

$$\Rightarrow \log_{10}\frac{P_i}{P_0} = \log_{10} 10^{10}$$

$$\Rightarrow \frac{100}{P_0} = 10^{10}$$

$$\Rightarrow P_0 = \frac{1}{10^8} = 10^{-8}$$

$\therefore$ x = 8

रिपिटर्स बैच का सर्वश्रेष्ठ परिणाम
सिर्फ मोशन के साथ

MOTION™

Another opportunity to strengthen your preparation

UNNATI
CRASH COURSE
JEE Main May 2021
at Kota Classroom

- **40 Classes** of each subjects
- **Doubt Clearing** sessions by **Expert faculties**
- **Full Syllabus Tests** to improve your question solving skills
- Thorough learning of concepts with regular classes
- Get **tips & trick** along with sample papers

Course Fee : ₹ **20,000**

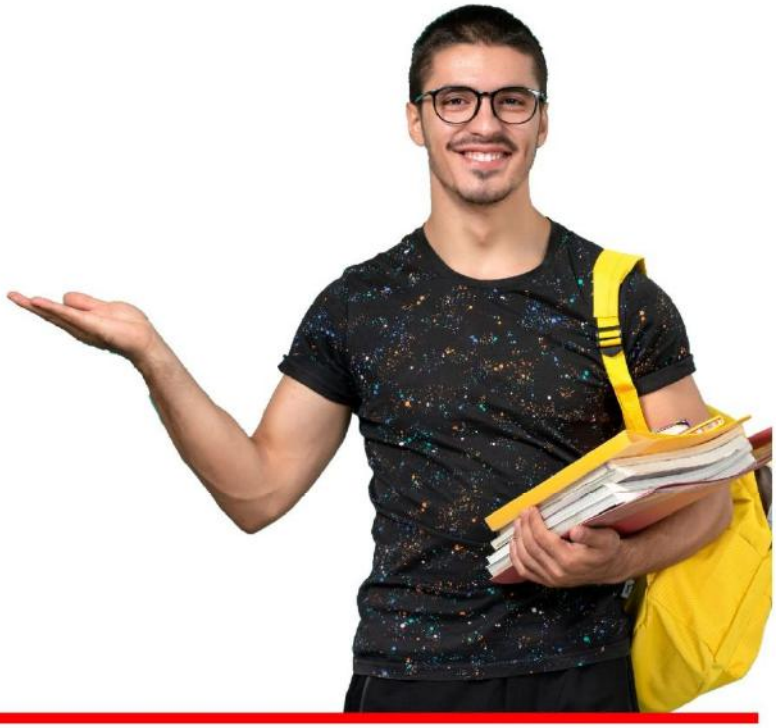

Start your **JEE Advanced 2021** Preparation with

UTTHAN
CRASH COURSE
at Kota Classroom

- Complete course coverage
- **55 Classes** of each subject
- **17 Full & 6 Part syllabus** tests will strengthen your exam endurance
- **Doubt clearing sessions** under the guidance of expert faculties
- **Get tips & trick** along with sample papers

Course Fee : ₹ **20,000**

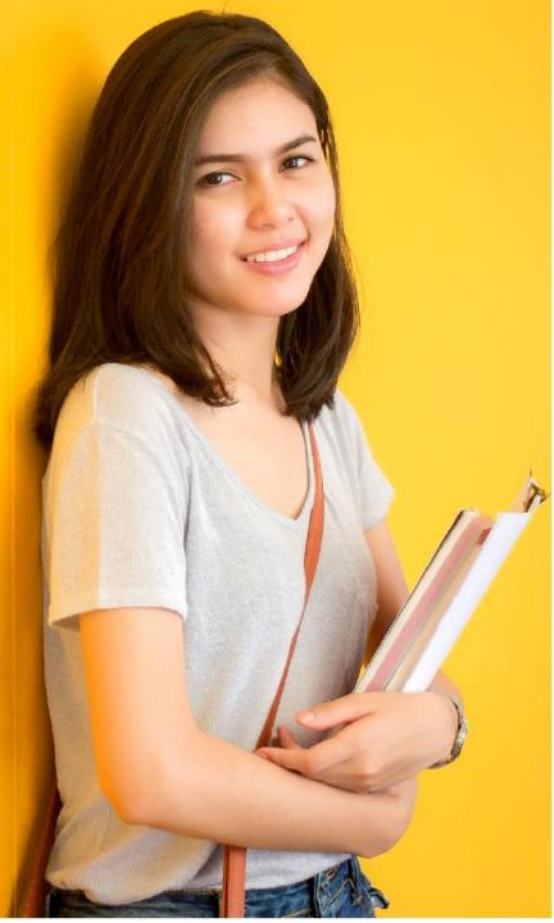